Tangram Polygon Challenge

Try making the polygons using different numbers of tangram pieces. Draw your findings on the chart below. Some solutions may not be possible.

# of Pieces ➔	1	2	3	4	5	6	7
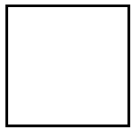 Square							
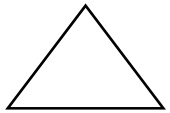 Triangle							
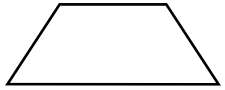 Trapezoid							
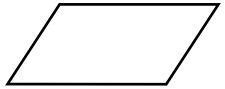 Parallelogram							
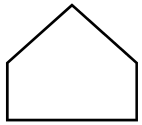 Pentagon							